KS2 Problem of the Day

Friday 9th March 2018

1

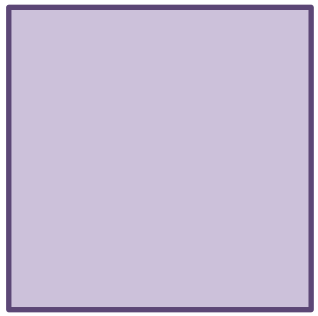

A square has a perimeter of 48 cm.

The square is cut in half.

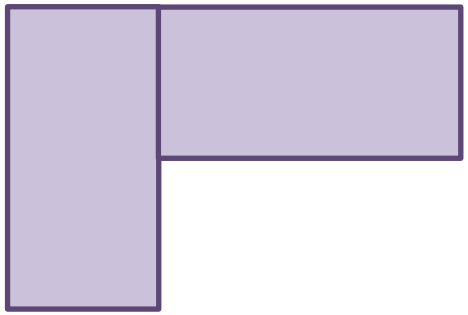

The two halves are put together to make this shape.

What is the perimeter of the new shape?

2

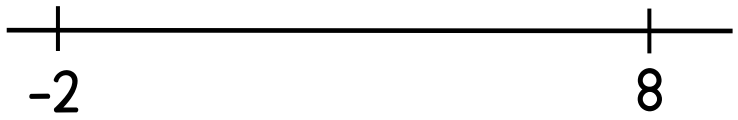

What number is halfway between -2 and 8?

3 Bilal receives some birthday money.

He spends a quarter of it repairing his bike.

He has £24 left.

How much money did he receive for his birthday?

White Rose Maths