Polar Regions I Spy and Add to 10

Count the number of each type of polar-themed picture needed in the addition number sentence. Write the numbers in the boxes to create and then solve an addition number sentence.

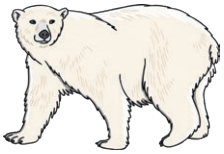

___ + 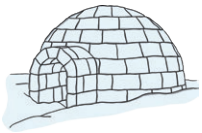 ___ = ___

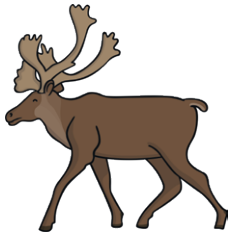

___ + 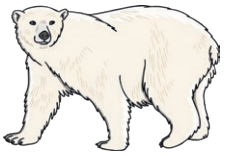 ___ = ___

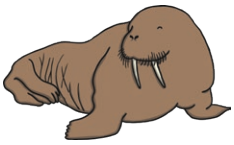

___ + 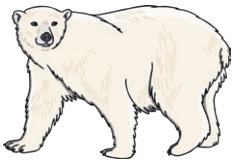 ___ = ___

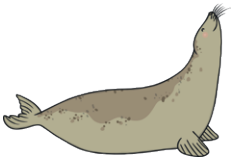

___ + 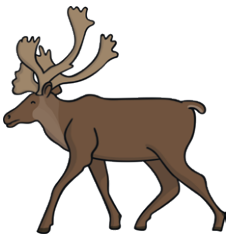 ___ = ___

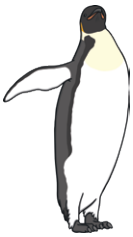

___ + 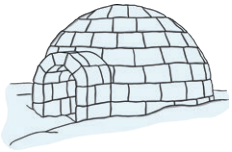 ___ = ___